NAME_____

Surface Area of Cones

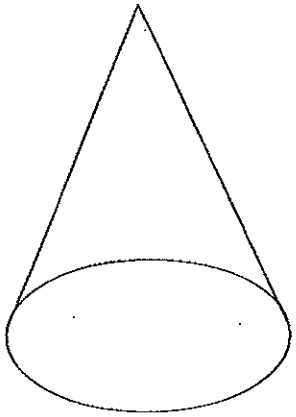

The formula for the surface area of a cone is...

Evaluate the surface area of each cone. Show all of your work.

1.

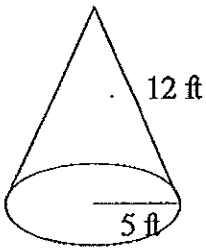

2.

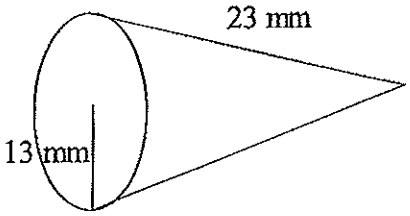

3.

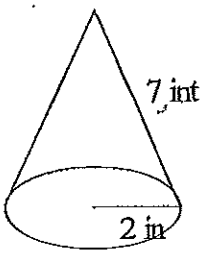

4.

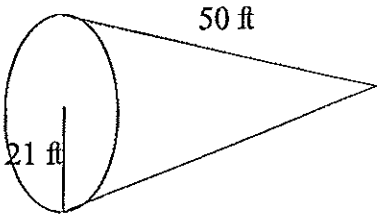