Integrated 1

Name: _____

Volume of Cylinders: Evaluate the Volume of each cylinder. Show all of your work.

Formula:

1)

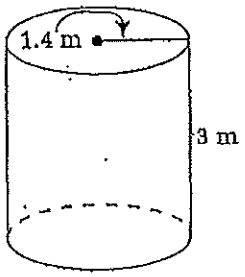

2)

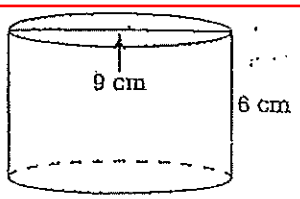

3)

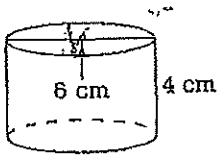

4)

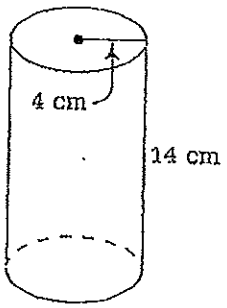

5)

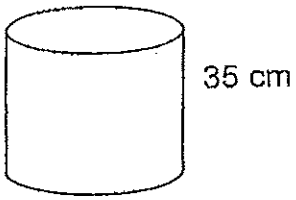

Diameter = 22 cm

6)

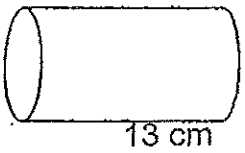

r = 4 cm