Notes on Angles Relationships

Name:_____

7th Grade Math

Complementary Angles-

Supplementary Angles-

Vertical Angles-

Adjacent Angle-

Finding Missing Angles

For the following problems find the measure of all the missing angles

1.

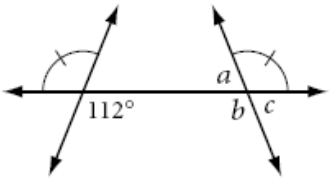

a = _____

b = _____

c = _____

2.

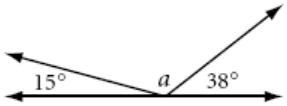

a = _____

3.

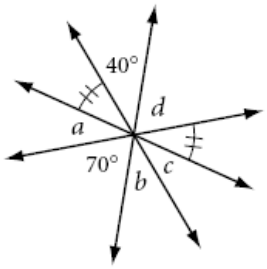

a = _____

b = _____

c = _____

d = _____

4.

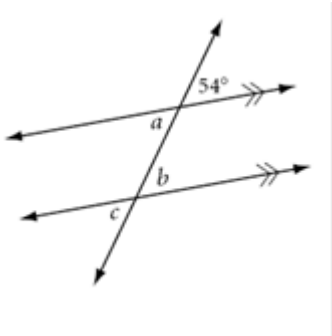

a = _____

b = _____

c = _____

5.

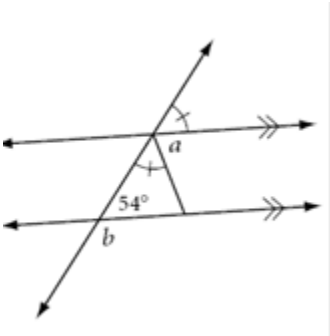

a = _____

b = _____