Evaluate the surface area of each object. Show all of your work.

1.

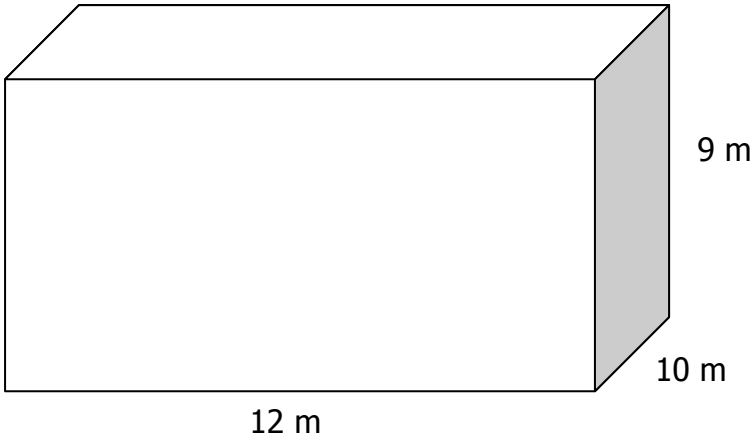

#1 answer: _____

2.

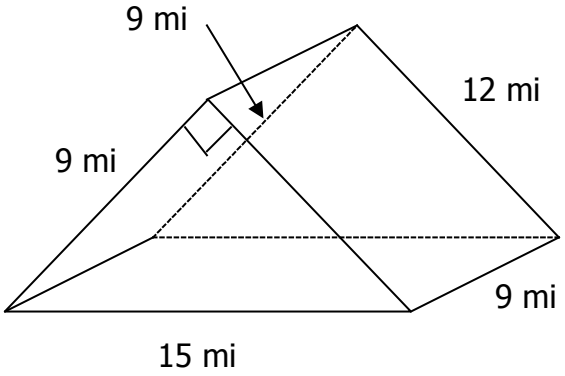

#2 answer: _____

3.

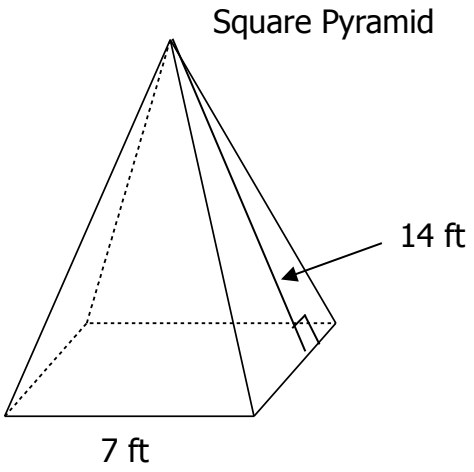

#3 answer: _____

4.

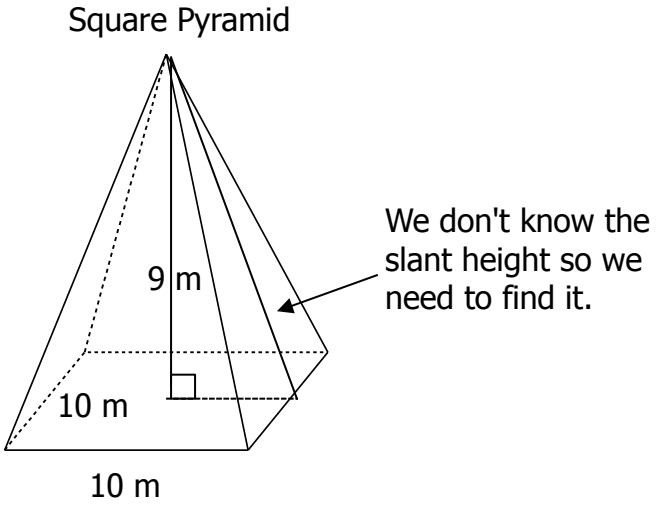

#4 answer: _____